2

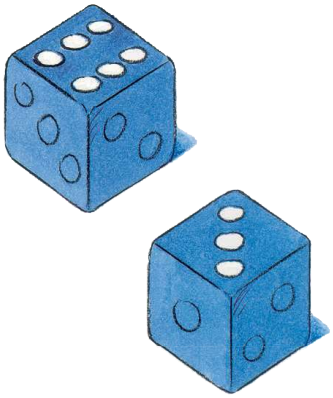

7 – 2 = ___

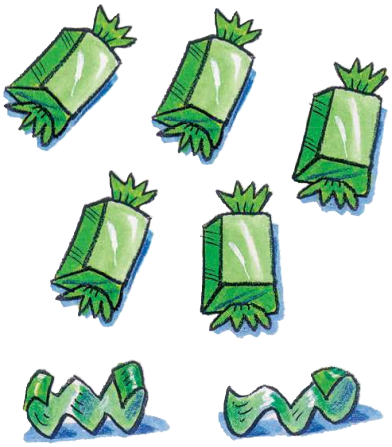

4 + 2 = ___

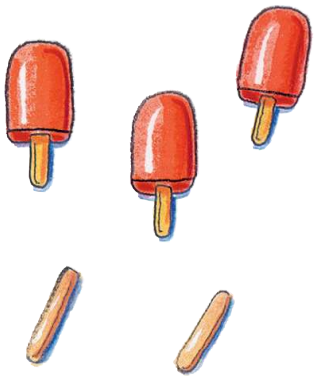

6 + 3 = ___

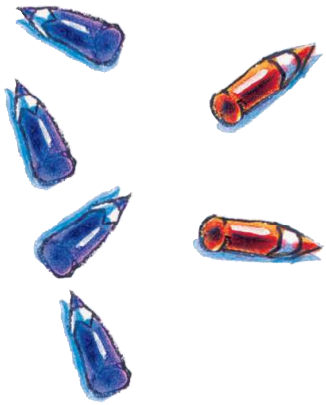

5 + 4 = ___

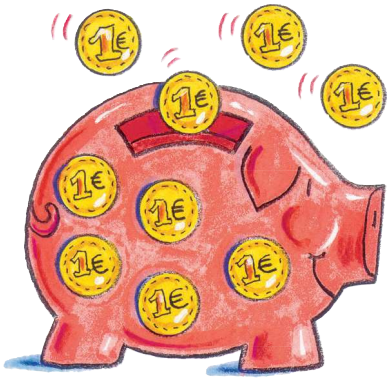

5 – 2 = ___

6 – 1 = ___

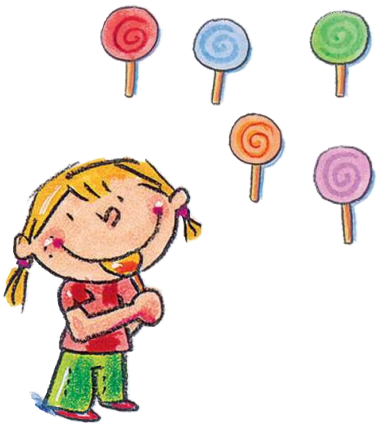

Mathe-Stars Knobel- und Sachaufgaben 1 · ISBN 978-3-637-00548-8